ATMIYA VIDYAPEETH
GANDHIDHAM
SUMMER VACATION WORK SHEET (2021-2022)

CLASS: - V **SUBJECT: - ENGLISH**

READING

Q1.

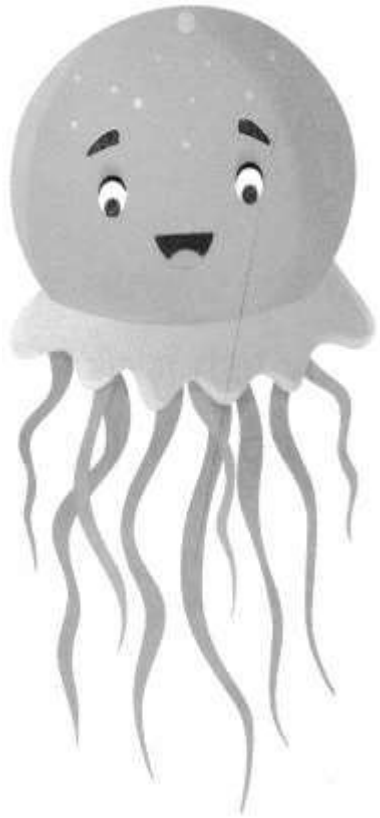

Read the following passage and answer the following questions.

Jellyfish are not really fish. They have no heart, no brain, no kidney, no lungs or gills, no blood—- none of the organs we think are needed to live. They have a mouth, tentacles and tissues which digest food. Tentacles are body parts which are used by animals to feel, catch a prey or move.

Jellyfish live in the sea and are found in all oceans. Some jellyfish live in fresh water. Jellyfish are mostly made up of water and their inside parts are held in place by a thin layer of skin. Jellyfish looks like umbrella. A group of jellyfish is called a 'bloom', 'swarm' or 'smack'. Jellyfish eats plankton. Some sea turtles eat jellyfish.

A. On the basis of your understanding of the above passage, write 'T' for True and 'F' for False for the statements given below. Write your answers in the spaces given.

1. Jellyfish are not fish. _____
2. Tentacles digest the food a jellyfish eats. _____
3. Jellyfish breathe through gills. _____
4. The word in the passage which means 'part of the body' is 'organ'. _____
5. Sea turtles eat Jelly fish. _____

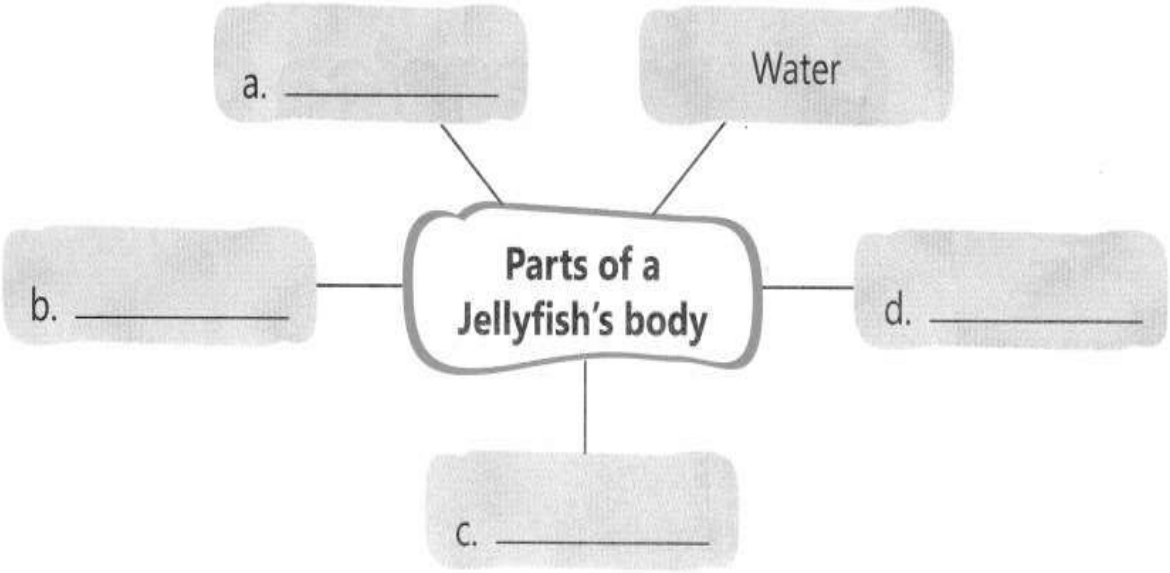

B. Taking information from the passage, complete the following web.

C. Fill in the blanks with suitable words from the passage above.
1. Jelly fish looks like an ……
2. Group of Jelly fish is called ……

Q2. Read the following poem and answer the following questions.

In autumn down the beechwood path
The leaves lie thick upon the ground.
It's there I love to kick my way
And hear their crisp and crashing sound.
I am a giant, and my steps
Echo and thunder to the sky.
How the small creatures of the woods
Must quake and cower as I pass by!
This brave and merry noise I make
In summer also when I stride
Down to the shining, pebbly sea
And kick the frothing waves aside.- James Reeves
(**beechwood**- a wood with beech trees, **cower**- shake with fear, **stride**- walk quickly with long steps)

1.

2. Fill in the blanks.

   a. In _____ season the leaves lie thick on the ground.
   b. The small creatures of the woods ____ and cower as I pass by.

CREATIVE WRITING

Q1. Write a paragraph of 150 words on – Water- the source of life.

Q2. Your uncle has sent you a beautiful watch on your birthday. Write a letter to him thanking him and telling him how badly you needed it.

Q3.

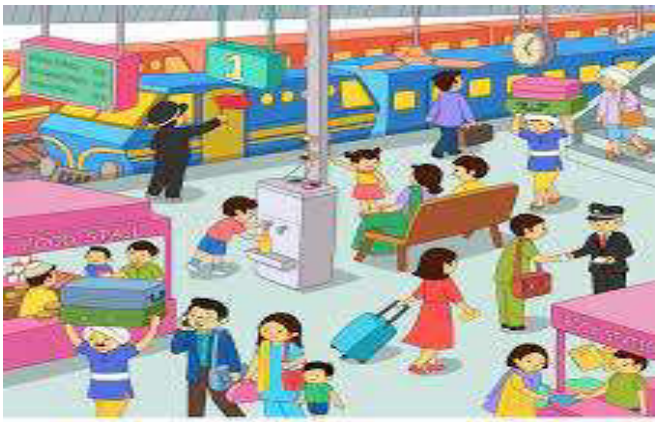

Look at the picture and write few lines about it.

mpt-26 At the railway station picture talk

GRAMMAR

A. <u>Underline</u> the common nouns and <u>circle</u> the proper nouns in the sentences.

Mr. Fan runs in the park every Sunday.

Caroline lives in an apartment on Caton Avenue.

Jacob is taking a plane to California.

The zoo will be closed on Labor Day.

B. Change the nouns in bold from feminine/masculine to masculine/feminine.

1. My **uncle** visits **his nephew** every weekend.
2. The **lady** has several **drakes** on her farm. _____
3. The **daughter** is more talkative than **her mother**. _____
4. Does any **actor** like to play the role of the **prince**? _____
5. Their **queen** is a **widow**. _____

Plural Nouns

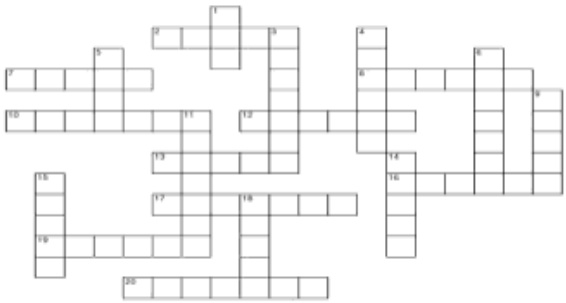

Fill in the puzzle with the plural form of each word.

www.HaveFunTeaching.com

ACROSS

2 Tooth.
7 Wife.
8 Snake.
10 Party.
12 Leaf.
13 Box.
16 House.
17 Finger.
19 Knife.
20 Basket.

DOWN

1 Man.
3 Hammer.
4 Bush.
5 Foot.
6 Bench.
9 Girl.
11 Story.
14 Shoe.
15 Sock.
18 Goose.

WORD BANK: Baskets, benches, boxes, bushes, feet, fingers, geese, girls, hammers, houses, knives, leaves, men, parties, shoes, snakes, socks, stories, teeth, wives.

Name:_____

Subject and Predicate

Directions: Color the subject blue and the predicate red.

1. The horse likes to eat hay.
2. The students studied hard for the test.
3. My mom loves me very much.
4. My dad's cell phone has a funny ring.
5. The bee drank the nectar from the flower.
6. My parents said that I could get a dog.
7. My friends and I like to swing at the park.
8. Mudge grew to be very large.
9. Henry and Mudge are best friends.
10. Henry really wanted a dog.

- **Write these words in your Hand made dictionary:**
  1. **Incandescent-** Full of strong emotions and passionate
  2. **Tranquility-** calm
  3. **Acrimonious-** bitter
  4. **Agape-** (of a person's mouth) wide open in surprise or wonder.
  5. **Dire-** extremely urgent or very poor quality
  6. **Gutted-** extremely painful
  7. **Convivial-** friendly
  8. **Comrade-** friend
  9. **Muddle head-** someone who is confused or cannot think
  10. **Vomit-** puke

- **Complete cursive till page 25.**

ATMIYA VIDYAPEETH

GANDHIDHAM

SUMMER VACATION WORK SHEET (2021-22)

CLASS:-V **SUBJECT :- HINDI**

. 1 निम्न गद्यांश को पढ़कर पूछे गए प्रश्नों के उत्तर लिखो।

वृक्ष यानी पेड़ हमारे जीवन के लिए सबसे ज्यादा जरूरी है। वृक्ष ही हमें जीवन देते हैं। वृक्षों से हमें प्राणवायु यानी ऑक्सीजन मिलती है। जिससे हम साँस ले पाते हैं। वृक्ष मिट्टी को कटने से रोकते हैं । वृक्षों से ही हमें लकड़ी मिलती है, जो जन्म से लेकर मृत्यु तक हमारे पास काम आती है। लेकिन आजकल मनुष्य अपने स्वार्थ के लिए वृक्षों को बिना सोचे - समझे काट रहे हैं, जिससे धीरे-धीरे धरती पर हरियाली कम होती जा रही है, और प्रदूषण बढ़ता जा रहा है । प्रदूषण के कारण मनुष्य ही नहीं पशु- पक्षियों तथा जीव जंतुओं का जीवन भी संकट में है। यदि हम अब भी नहीं संभले तो वह दिन दूर नहीं जबहमें साँस लेने के लिए भी मशीनों की आवश्यकता लेनी पड़ेगी।

क. वृक्ष हमें क्या - क्या देते हैं ?

ख. वृक्षों के कटने से क्या नुकसान हो रहा है ?

ग. यदि वृक्षों का काटना नहीं रोका गया तो हमें साँस लेने के लिए किस चीज की आवश्यकता पड़ेगी?

घ. 'वृक्ष ' के दो पर्यायवाची शब्द लिखो।

ड़. गद्यांश के लिए उचित शीर्षक लिखो।

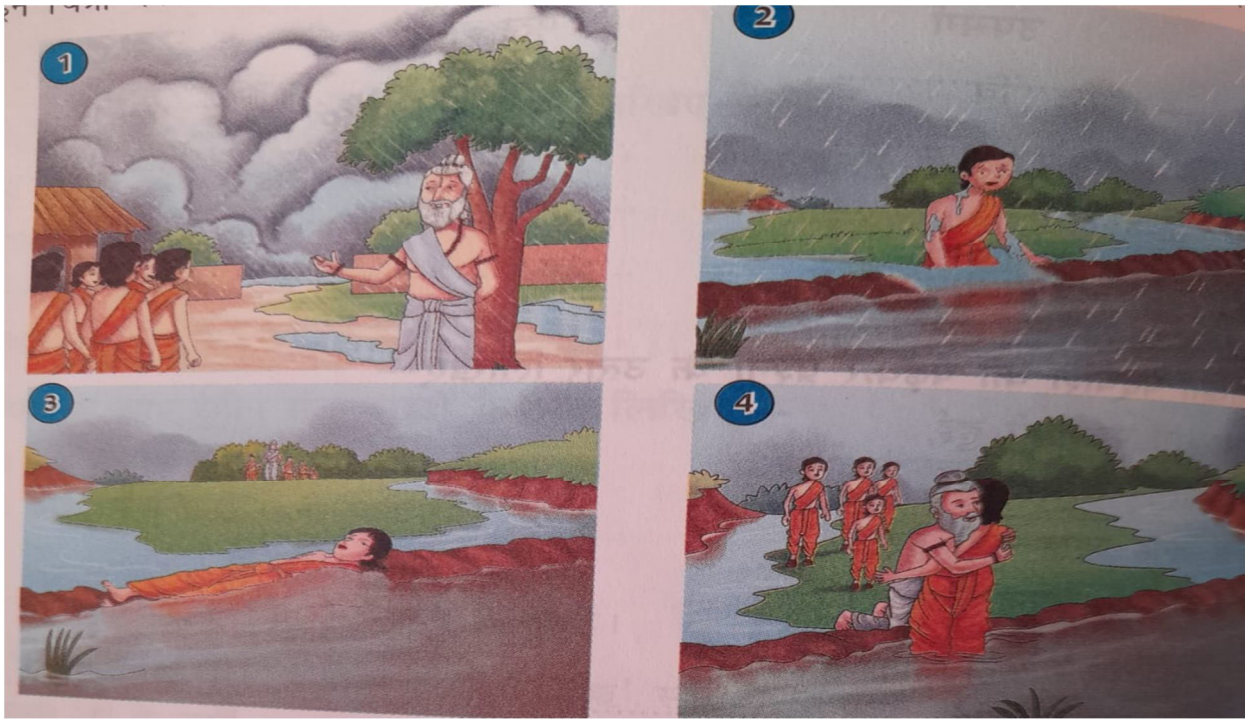

प्र. 2. चित्र को देखकर अपने शब्दों में क्रमबद्ध रूप से कहानी लिखिए।

प्र. 3. निम्न में से किसी एक विषय पर अनुच्छेद लिखो।

क. जल ही जीवन है (जल सरंक्षण)

ख. कोरोना वायरस से बचाव

प्र. 4. दी गई भाषाओं की लिपियों के नाम लिखो।

भाषा	लिपि
क) हिंदी	_____
ख) अंग्रेजी	_____
ग) गुजराती	_____
घ) पंजाबी	_____
ड़) उर्दू	_____

प्र. 5. रिक्त स्थान भरो-

क) दुनिया में सबसे अधिक बोली जाने वाली भाषा..... है।

ख) भाषा के शुद्ध रूप का ज्ञान .....कराता है।

ग) हिंदी को भारत की राजभाषा..... सितंबर 1949 को घोषित किया गया।

घ) हरियाणा में..... भाषा बोली जाती है।

ड़) बच्चा जो भाषा सबसे पहले अपने परिवार से सीखता है उसे, ,..... कहते हैं।

प्र. 6 वर्ण - विच्छेद करो।

क) रेडियो - _____

ख) क्रिकेट - _____

ग) साइकिल -. _____

घ) पढ़ाई - _____

ड़) विज्ञान - _____

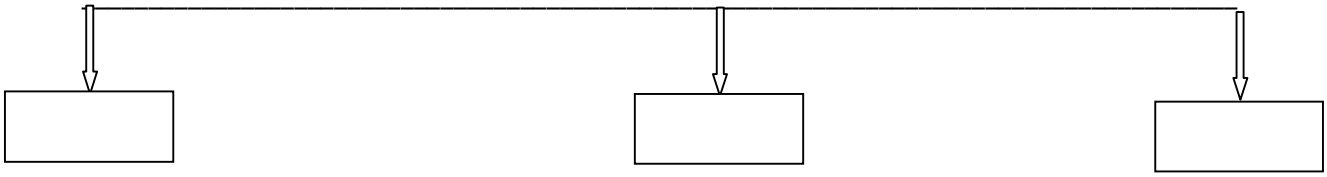

प्र. 7 स्वर के भेदों के नाम लिखो।

स्वर के भेद

प्र. 8 दूसरी भाषाओं से आई आगत ध्वनियाँ और उन से बने दो -दो शब्द लिखो।

आगत ध्वनियाँ		शब्द	
_____	_	_____	_____
_____	_	_____	_____
_____	_	_____	_____

ATMIYA VIDYAPEETH
GANDHIDHAM
SUMMER VACATION WORK SHEET (2021-2022)

CLASS:- V **SUBJECT: - Mathematics**

Q1. Fill in the blanks:

1) In International system of numeration, starting from the extreme right put commas after the ___, ____ and _____ digits.
2) The place value of 5 in 105, 020, 540 is _____.
3) What is ten less than ten lakh? _____
4) 1,856 rounded off to the nearest 1,000 is _____.
5) Which is greater – 3,45,673 or 4,67,720?
6) Dividend = (_____ x Quotient) + Remainder
7) A _____ has two end points.
8) A _____ is formed by a vertical line and a horizontal line.
9) 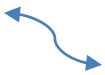 is a _____ line.
10) A straight angle measures _____.

Q2. Do as directed:

1) Write the given number and its number name in both Indian and International systems of numeration: 40653781
2) Write 805377398 in the International place value chart.
3) Find the sum and the difference of the place values of 9 and 4 in 8,92,46,313.
4)

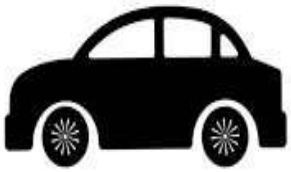

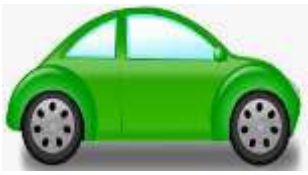

Add the prices of the given cars:

₹ 23,14,213 + ₹ 42,40,365

5) Find the missing digits:

	TL	L	Tth	Th	H	T	O
	3	?	8	?	7	?	5
+	?	1	?	4	9	6	?

6) Subtract 1,34,27,605 from 5,87,39,825

7)

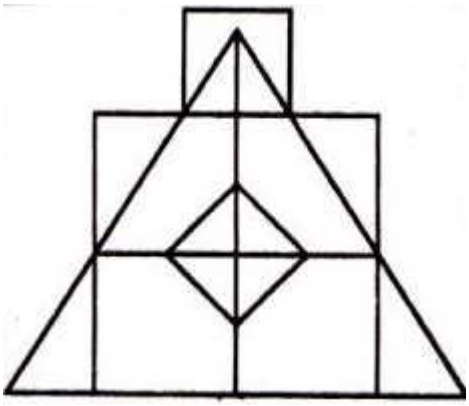

Count the number of △ in the given figure:

8) Write the dividend, quotient, remainder and divisor of the given sum:

```
      015
32 ) 487
     -0
      48
     -32
      167
     -160
        7
```

9)

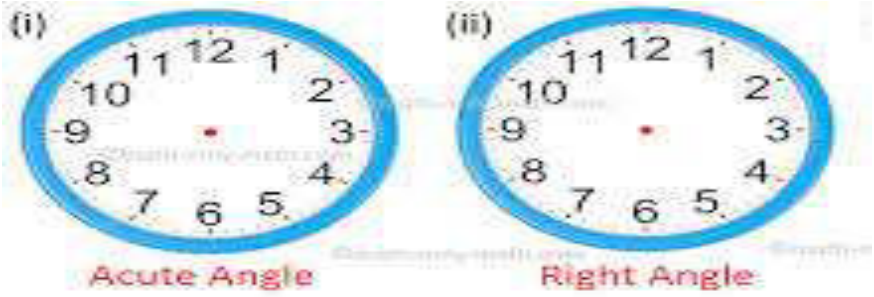

Draw the below mentioned angles:

Q3. Solve the following word problems:

1) What number is 10,00,000 more than the largest 8-digit number?
2) Given below is the population of the countries. Take the data and answer the questions below:

Country	Population
United States	23,45,67,321
Japan	34,56,98,101
Russia	13,78,04,678
China	36,78,45,809
India	24,89,97,321

   a) Arrange the populations in ascending order.
   b) Write the population of India as per International system of numeration.
   c) Which country has the largest population?
3) A school library has 3,73,474 books in total. Round it off to nearest 100; 1,000 and 10,000.
4) Draw the following lines:
   a) Slanting line
   b) Vertical line
   c) Horizontal line

Q4. Mental maths:

a) Complete the pattern:

16 x ◯ = 96 16 x ◯ = 960 16 x ◯ = 9,600

16 x ◯ = 96,000 16 x ◯ = 9,60,000 16 x ◯ = 96,00,000

b)

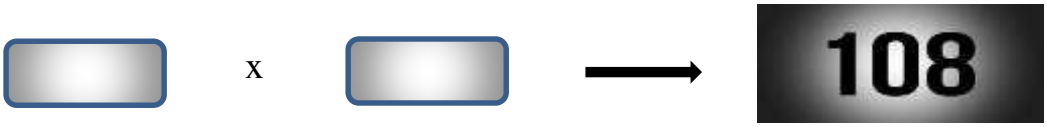

Choose 2 numbers from the box whose product is 108 and write in the empty boxes.

12	6	8
14	7	18

c) <u>Fill in the blanks</u>:

1) 8,247 ÷ 1 = _____
2) 9,64,999 × 100 = _____
3) 8,65,123 + _____ = 8,65,123
4) 67,450 - 67,450 = _____
5) 543 × 684 × 0 = _____

ATMIYA VIDYAPEETH
GANDHIDHAM
SUMMER VACATION WORK SHEET (2021-2022)

CLASS: - V **SUBJECT: - Environmental Studies**

Q1. Choose the correct answer.

1. The outer covering of a seed is known as _____.
a. seed coat **b. scar** **c. seed leaf**

2. The Dandelion seeds are dispersed by _____.
a. water **b. wind** **c. animals**

3. Helen Keller received the Presidential Medal of _____.
a. Bravery **b. Excellence** **c. Freedom**

4. Nomads live in _____.
a. tents **b. huts** **c. buildings**

5. Anne taught Helen the alphabet by tapping on her _____.
a. cheek **b. palm** **c. shoulder**

Q2. Fill in the blanks.

1. Helen developed a fever which made her unable to _____.

2. The growing baby plant is known as _____.

3. _____ move from place to place in search of pastures for their cattle or to trade.

4. At twenty, Helen Keller entered _____ college.

5. The _____ plant grow near water.

Q3. Match the following.

1. Seeds with spine	

	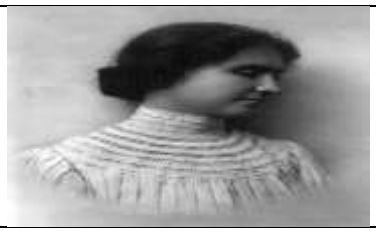
2. The Braille alphabet	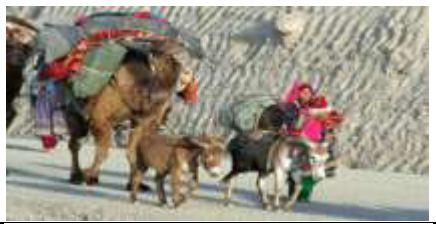
3. Nomads	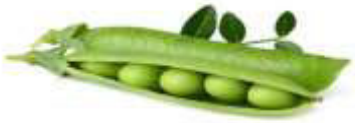
4. Refugee camps	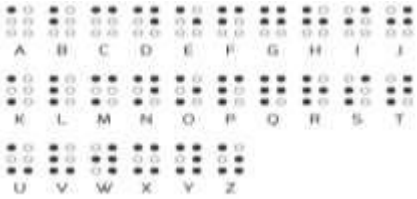
5. Pea pods	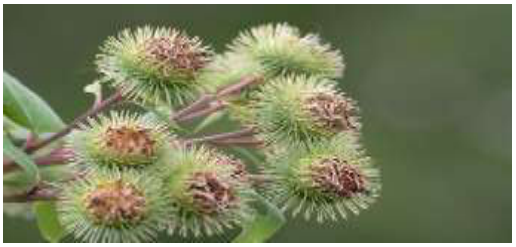
6. Helen Keller	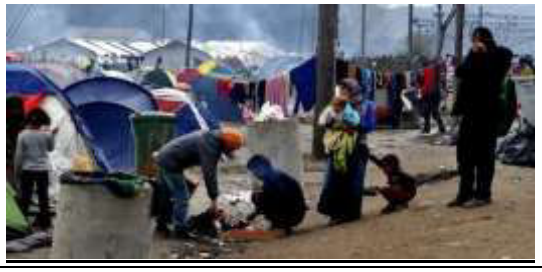

<u>Q4. Write whether the statements are true or false.</u>

1. Seeds can start growing without water.

2. The seed coat does not protect the seed.
3. The partition of India took place in 1950.
4. Helen Keller was born in June 1880 in a farm in Alabama.
5. Shirin's family left Lahore to live in India.

Q5.Identify the mode of seed dispersal and match the following.

1. Wind dispersal	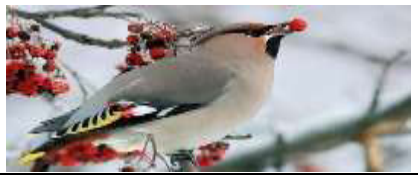
2. Water dispersal	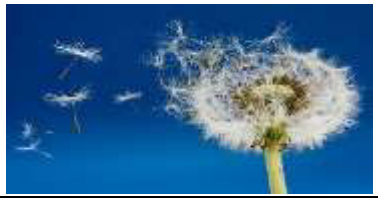
3. Dispersal by animals	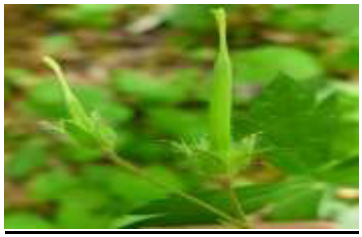
4. Fruits that explode	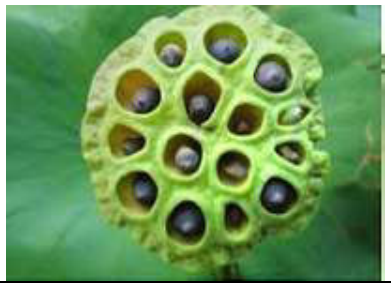

Q6. Answer the following.

1. How does a seed absorb water?

2. How did Helen Keller lose her sight?

3. List some reasons why people move.

4. Why did Pema not want to leave Lucknow?

5. What are the conditions necessary for the germination of seed?

Q7. Answer in brief.

1. Draw and name the different parts of a seed.

2. What did Helen Keller do to help the cause of the handicapped?

Q8.

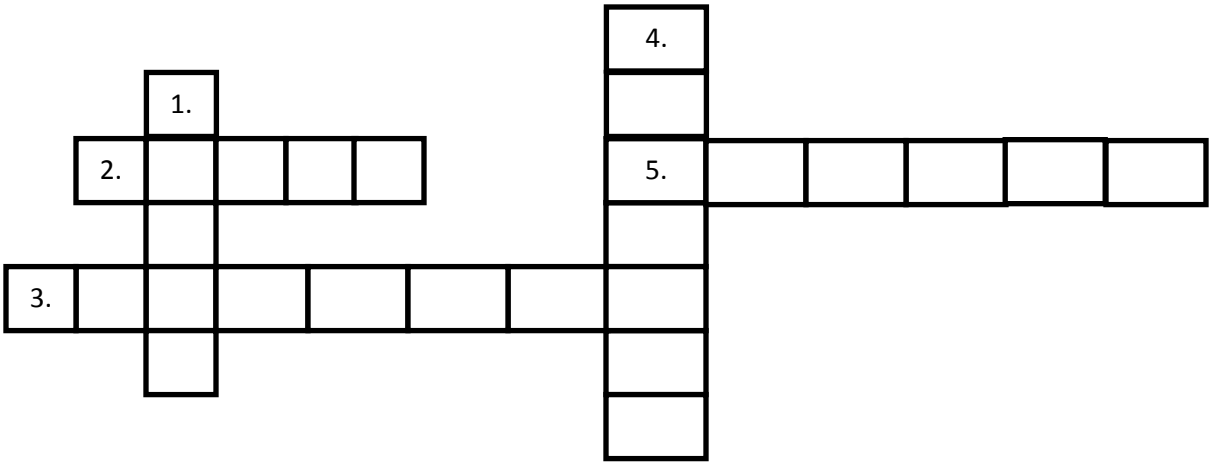

Complete the crossword puzzle.

1. An agent of dispersal.
2. A seed that is surrounded by fine hair.
3. A growing baby plant.
4. A seed that can flow in water.
5. A fruit seed that is dispersed by animals.

Q9.

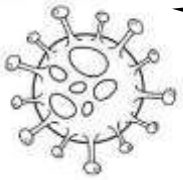

Complete the Covid-10 time capsule.

COVID-19 TIME CAPSULE

I am proud of myself because _____

I feel _____ to be back at school because _____

A picture of me in the lockdown

My favourite lockdown food

Something I enjoyed about lockdown

Something I foundhard about lockdown

People in my bubble

ATMIYA VIDYAPEETH
GANDHIDHAM
SUMMER VACATION WORK SHEET (2021-2022)

CLASS: - V **SUBJECT: - MORAL SCIENCE**

Q.1. Look at the following pictures. Write what will you do in each of the given situation:

1)

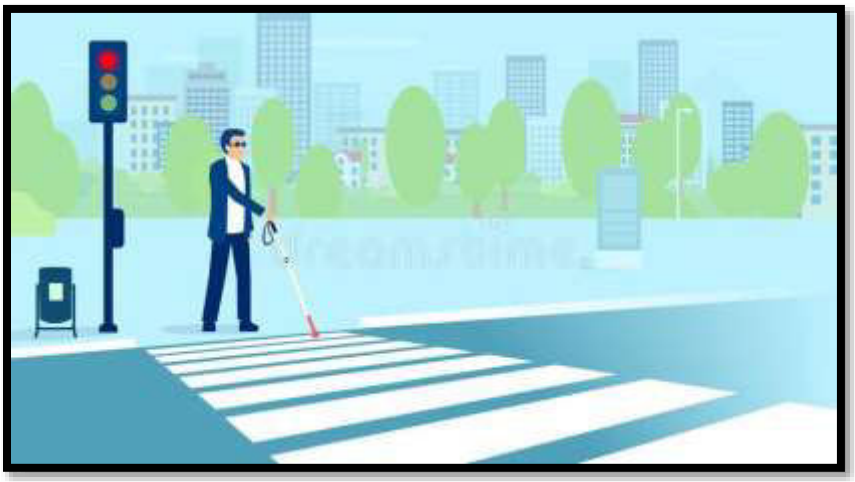

2)

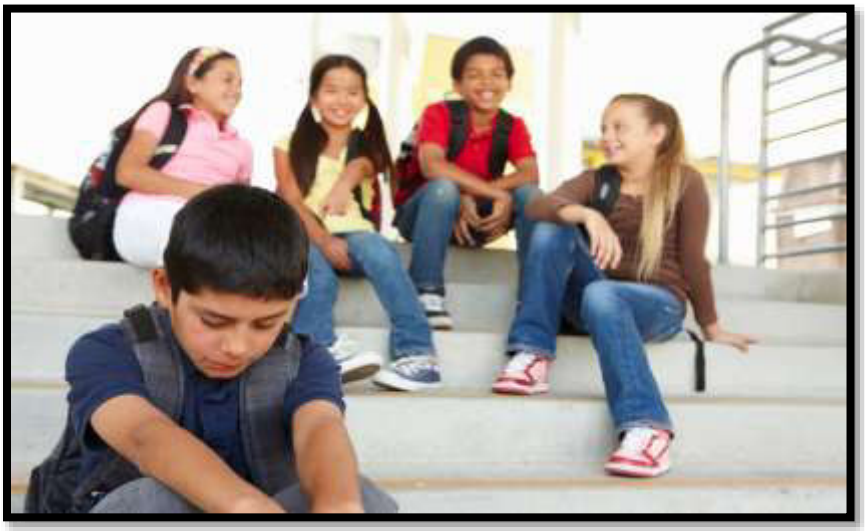

Q.2. Read the following situations and choose the correct answer:

1) **Your classmate has scored low marks as he was ill during the exams. He is afraid of coming to school, thinking that others might make fun of him. What would you do?**

a) It is not my problem that he has scored less marks. I will focus on my activities only.
b) I will support him, convince him to come to school. I will also stop others from troubling him and help him with the loss in his academics.

2) **A group of girls have approached you and your cricket team to let them play with all of you, as no other ground is available for them and they want to learn from you. Your team members refuse saying that Cricket is a sport for boys and they can't let girls play with them. What will you do?**

a) I agree with my team. Cricket is not for girls. I will ask the girls to go away.
b) I will support the girls. There is no specified gender for any sport. Girls are as capable as boys in each field.

Q.3. Being different is good. Stick 3 pictures titled " It's okay to be different". For example – It's okay to be short, It's okay to wear glasses etc. Use imagination and be creative.

Q.4. Fill in the blanks:

1) Roel and Tanmay loved the game of _____.

2) Roel was a _____ child.

3) We should treat everyone with _____.

4) Roel became a part of the team through proper _____ and _____.

5) We should not discriminate on the basis of _____, _____, _____ and _____.

6) _____ helped Roel to fulfill his dream.

Q.5. Look at the words in the grid. Find five words that make you good person.

L	T	H	O	N	E	S	T	Y	K
T	S	Z	K	R	W	U	P	T	P
R	A	S	I	F	G	H	K	M	V
U	X	C	N	V	B	N	T	U	E
T	D	E	D	I	C	A	T	E	D
H	Q	A	X	E	D	F	I	J	M
E	Y	I	O	P	X	B	M	R	S
P	U	N	C	T	U	A	L	I	L

Q.6. CASE STUDY

Go to the following link and read about a system of discrimination in Africa, Apartheid. Write a small paragraph on it and also the moral value that you learned based on your reading. You can also stick pictures and make it creative. Paragraph should be in your own words, do not copy from the Internet.

https://www.ducksters.com/history/civil_rights/apartheid.php

ATMIYA VIDYAPEETH
GANDHIDHAM
SUMMER VACATION WORK SHEET (2021-2022)

CLASS :- 5th **SUBJECT :- Gujarati**

MARKS :- 25

પ્રશ્ન-(૧) નીચેના પ્રશ્નોના ઉત્તર માટે આપેલા વિકલ્પોમાંથી સાચો ઉત્તર શોધીને [✓] માં લખો.

(૧) ભારતભૂમિને કવિ કયા નામથી સંબોધે છે?

(ક) સ્વર્ણભૂમિ [ ] (એ) શ્રેષ્ઠ ભૂમિ [ ] (ગ) દેવભૂમિ [ ]

(૨) ભારતમાતાનાં સૌ સંતાનો સાથે મળીને શું કરે છે?

(ક) વંદન [ ] (ખ) પ્રવચન [ ] (ગ) વાર્તા [ ]

(૩) ખેડૂતને કોનો ઉપદેશ ગમી ગયો?

(ક) શિષ્ય [ ] (ખ) ગુરુ [ ] (ગ) પત્ની [ ]

(૪) મહેનત કરવાથી કોણ કદી બીમાર પડતો નથી?

(ક) માનવી [ ] (ખ) યંત્ર [ ] (ગ) પંપ [ ]

(૫) નવરાં બેસી રહેનારની શું ઉઠતી નથી?

(ક) વાત [ ] (ખ) બીમારી [ ] (ગ) ઊંઘ [ ]

પ્રશ્ન-(૨) નીચેના વાક્યો સાચા [✓] છે કે ખોટા[×] તે જણાવો. [ ]

(૧) વાલ્મિકી મહાભારત ના લેખક છે. [ ]

(૨) ભારતમાતાનાં સૌ સંતાનો સમાન છે. [ ]

(૩) ખેડૂતોની મહેનત વધી ગઈ. [ ]

(૪) ગુરુ અને શિષ્ય ખેડૂત ને સમજાવી આગળ ચાલ્યા ગયા. [ ]

(૫) નવરા બેસી રહેનાર ની પાસે કદી બીમારી આવતી નથી. [ ]

પ્રશ્ન-(૩) કૌંસમાં આપેલ આ વિકલ્પો વડે ખાલી જગ્યા પૂરો.

(૧)..... ખેડૂતની દયા આવી. (શિષ્ય,ગુરુ)

(૨) ચા અને બીડીનું વ્યસન.....ને વળગ્યું. (ખેડૂત,શિષ્ય)

(૩) ખેડૂતને ગુરુનો.....ગમી ગયો.(વ્યાપાર,ઉપદેશ)

(૪) ગુરુને પોતાની..... સમજાઈ. (ભૂલ,પ્રગતિ)

(૫) ગુરુએ ખેડૂતપત્નીની..... માંગી. (સંપત્તિ,માફી)

પ્રશ્ન-(૪) ખેતી કામમાં ઉપયોગી સાધનોનાં ચિત્ર ઓળખી કૌંસમાંથી તેમનાં યોગ્ય નામ લખો.

(હળ, કોદાળી, ટ્રેક્ટર, દાતરડું, પાવડો)

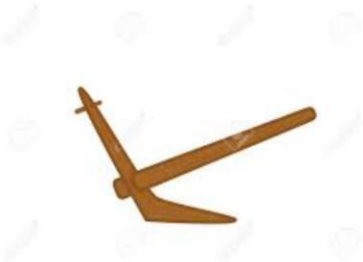

.....

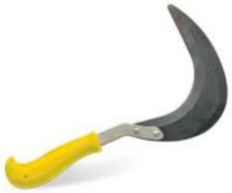

.....

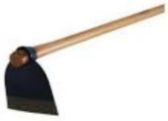

.....

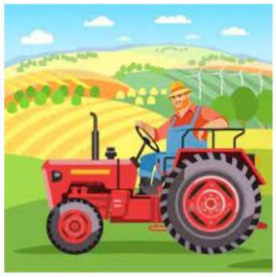

.....

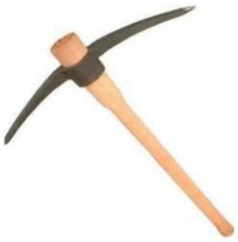

.....

પ્રશ્ન-(5) પાણી આપણને ક્યાંથી મળે છે, તે ચિત્ર જોઈ તેના નામ સાથે જોડો.

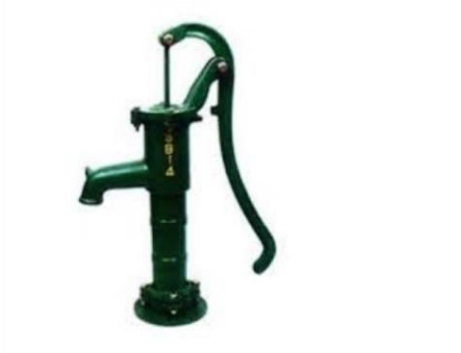

વરસાદ

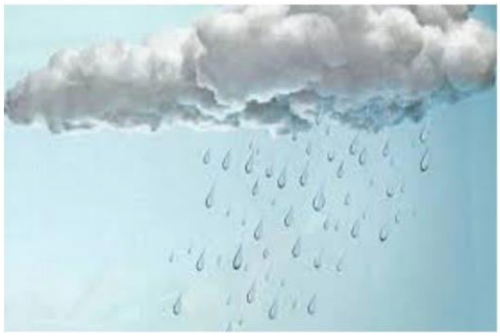

નદી

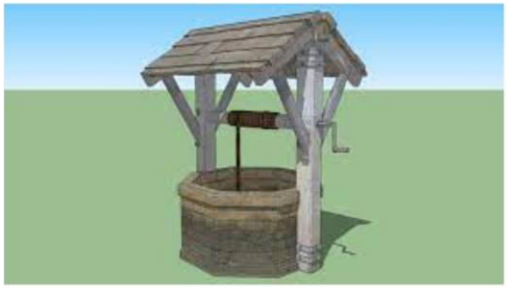

હેન્ડપંપ

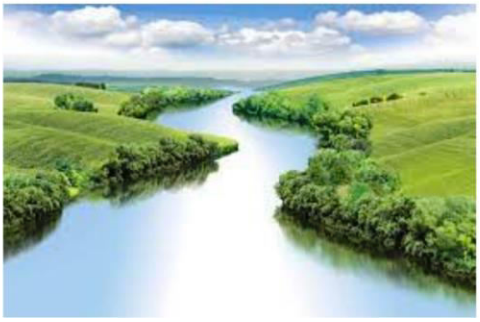

કુવા

ATMIYA VIDYAPEETH
GANDHIDHAM
SUMMER VACATION WORK SHEET (2021-2022)

CLASS: - 5
SUBJECT: - Sanskrit

तालिकात: संस्कृतशब्दम् अर्थसम्मुखम् लिखत–

नौ	ध	स	न
का	य	म्	दी
ता	ह	रि	ण:
ल:	ल	ता	ब

बेल – .....

तालाब – .....

नदी – .....

हिरन – .....

नाव – .....

. स्वनाम लिखत। वर्णवियोजनम् च कुरुत Write your name and disjoin the letters—

.....

. वर्णान् संयोजयत Join these letters—

ठ् + अ + क् + क् + उ + र् + अ: = ...

ऋ + ष् + इ: = ...ऋषि:.....

य् + अ + म् + अ + ल् + अ + म् = ...

ज् + अ + ल् + अ + प् + ओ + त् + अ: = ...

. वर्णसंयोजनम् कुरुत Join accordingly—

म्	म	मा	मि	मी	मु	मू	मृ	मॄ	मे	मै	मो	मौ	मं	म:
र्														
ल्														
व्														
ष्														
स्														
ह्														

चित्रम् विलोक्य शब्दान् पूरयत—

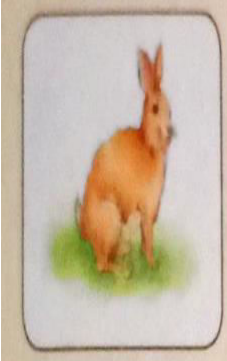

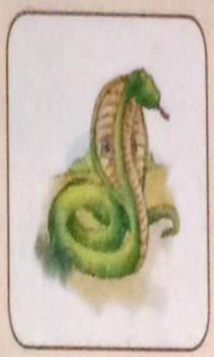

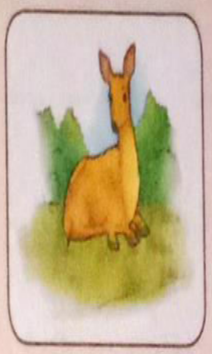

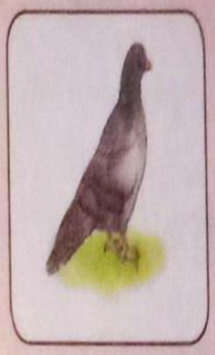

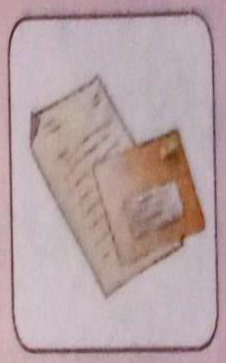

.....श..... .....र्पः ..... रि..... क.....तः प.....

शब्दम् अर्थेन मेलयत—

सूर्यः	कोयल
बकः	बच्चा
सिंहः	सूर्य
पिकः	शेर
बालः	बगुला

ATMIYA VIDYAPEETH
SESSION 2021-22
COMPUTER WORKSHEET
CLASS: - V

Q. Prepare presentation on My Favourite Game (Indoor/Outdoor/Technical) in Microsoft PowerPoint Presentation. **[10]**

- 1st slide should be your Name & Topic slide.
- Insert 10 slides.
- Each slide contain one picture.
- Apply transition, animation on the picture.

  Also save your presentation.

Q. Write the uses of Microsoft PowerPoint and write the steps of inserting slide in PowerPoint. **[5]**

Write the Shortcut keys for given below:- ` **[5]**

1. **Copy –**
2. **Cut –**
3. **Paste –**
4. **Underline –**
5. **Italic -**

Q: Write device name:-

Monitor	Keyboard	CPU tower	Webcam
Mouse	Printer	DVD drive	Flash drive
Speakers	Tablet	Headphones	Video Cam
Camera	Blank CDs	Microphone	E-Reader

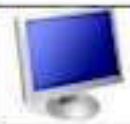		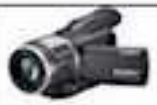	
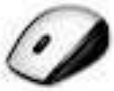		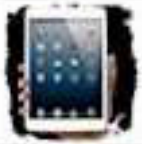	
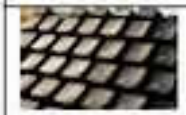		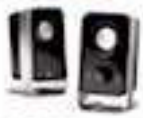	
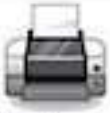		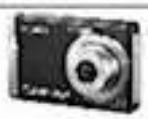	
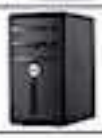		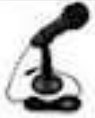	
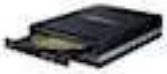		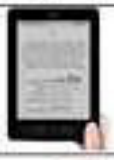	
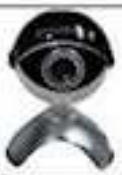		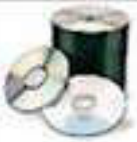	
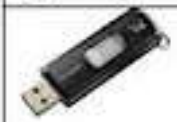		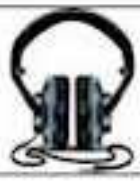	

ATMIYA VIDYAPEETH
GANDHIDHAM
SUMMER VACATION WORK SHEET (2021-2022)

CLASS: - V **SUBJECT: - GENERAL KNOWLEDGE**

Q1. Use the given picture clue and guess the group name for the different birds.

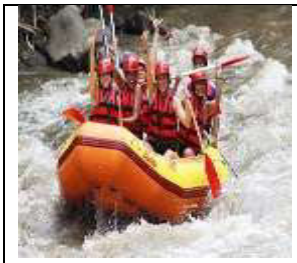	**1. a _____ of coots.**
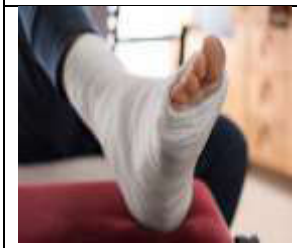	**2. a _____ of falcons.**
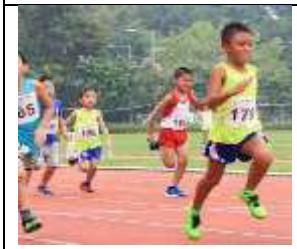	**3. a _____ of poultry.**
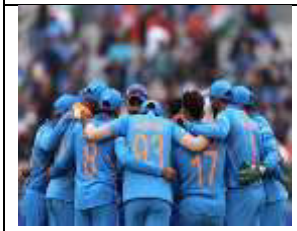	**4. a _____ of ducks.**
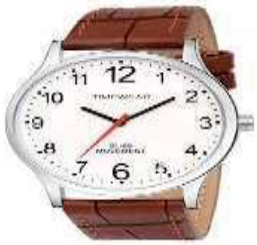	**5. a _____ of nightingales.**

Q2. Fill in the blanks.

1. _____ is the world's largest lake.
2. The _____ is the deepest river in the world.
3. The hottest natural temperature of 56.7 degree Celsius was recorded on 10 July, 1913 at _____.
4. _____ is the largest river in the worlds.
5. _____ in Meghalaya, is the rainiest place in the world.

Q3. Read the description of some interesting profession and find them in the word search.

S	H	N	A	W	Q	G	H	J	M
A	C	T	O	R	S	L	H	T	S
W	L	E	L	F	P	S	G	A	T
E	O	M	A	G	I	C	I	A	N
D	W	C	D	Z	O	E	R	F	G
V	N	F	A	R	T	I	S	T	H
X	F	D	M	X	L	V	D	V	R
Q	S	A	V	S	M	H	W	O	K
L	M	P	O	T	T	E	R	T	L

1. A person who performs in films or plays.
2. A person who uses a wheel or a kiln to make a earthenware.
3. A funny person, in a circus who makes people laugh.
4. A person whose works are displayed in galleries and museums.
5. A person who entertains the audience with his amazing tricks.

Q4.

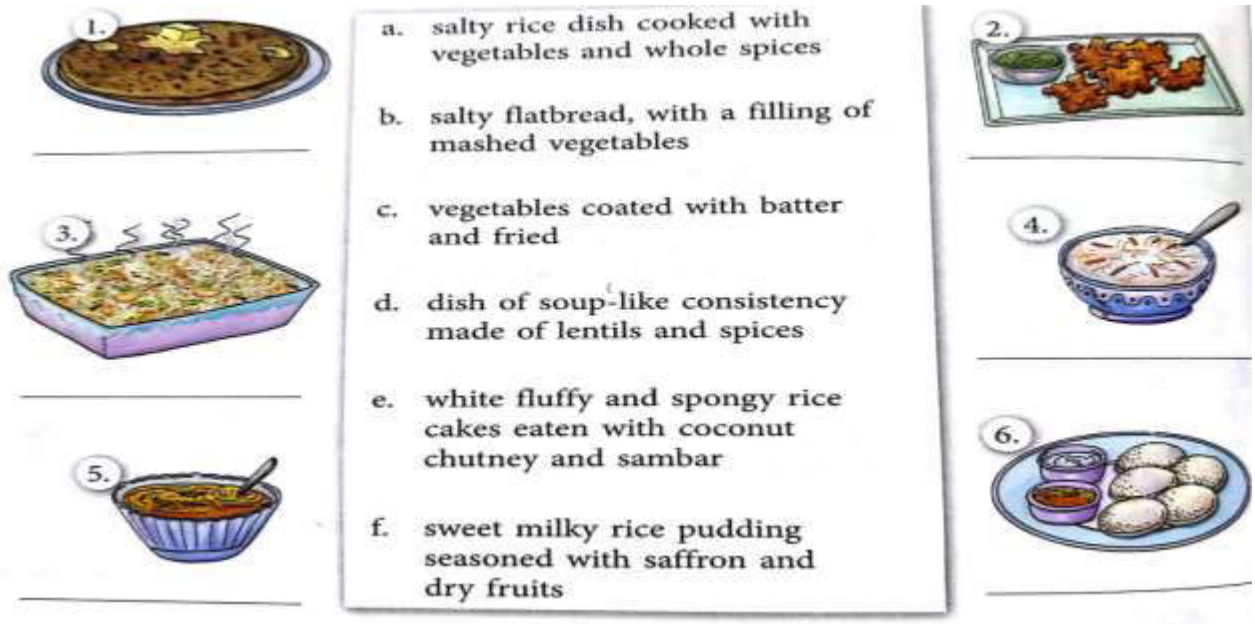

Match the dishes with their descriptions. Also write the name of the dish in the space provided.

Q5. Here's a grid with words related to the sights, sounds, smells, tastes and textures of food which can be used to describe a food.

SIGHTS	SOUNDS	SMELLS	TASTES	TEXTURES
Golden	Bubbling	Sharp	Tangy	Hot
Pink	Popping	Spicy	Crispy	Sticky
Colourful	Crunchy	Buttery	Salty	Cold
Round	Slurpy	Pungent	Spicy	Gooey
Dark	Whirring	Sugary	Sweet	Jammy

- **Choose any three words from the above table that describes the foods given below.**

• **Ice Cream**			
• **Popcorn**			
• **Biscuits**			
• **Bhelpuri**			
• **Hot and Sour Soup**			